Maths

1 Calculate.

2,140 + 794 = 2,934

10,000 − 4,192 = 5,808

3,261 × 7 = 22,827

276 ÷ 4 = 69

5 Amy completes the calculation 145 ÷ 6
She gets a remainder of 7
Explain how you know Amy is incorrect.

If the divisor is 6 then the remainder cannot be greater than 5

6 Pencils are put into packs of 24
There are 3,608 pencils.
How many packs of pencils can be made?

150 full packs 8 pencils left over.

How many more pencils are needed to make another full pack?

16

7 Complete the missing numbers.

8 × 6 = 4 × 12

222 ÷ 6 = 444 ÷ 12

2 Complete the missing digits.

	2	3	7	4
+	3	1	4	3
	5	5	1	7

3

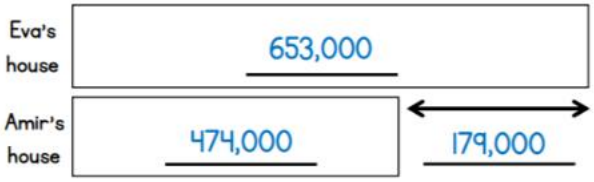

Eva's House is worth £653, 000
Amir's house is worth £179, 000 less than Eva's house.

Complete the bar model to represent the information.

4

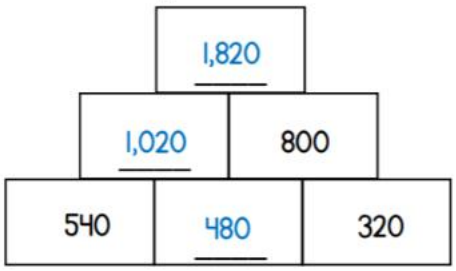

Complete the addition pyramid.

English – relative clause 'relatives' activity Check your work with an adult using your revision guide or the relative clause checklist I gave you on Wednesday's worksheet.
Foundations Subject – Rights Respecting There was no right or wrong answer for this work that I set. I thought it was just a lovely opportunity for you to get creative – I would love for anything you did do to be brought back into school on our return.