Shotton Hall Primary School
Working together to
S H I N E
Successful, Happy, Inspired and Nurtured towards Excellence

Yr 2, 22.06.20

Maths- multiplication

Fluency

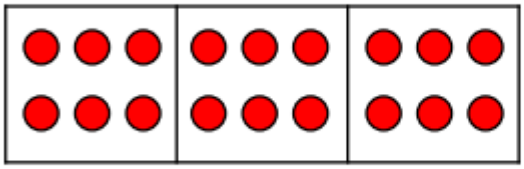

Complete the sentences to describe the equal groups.

___ + ___ + ___ = 18

___ × ___ = 18

There are ___ equal groups with ___ in each group.
There are three ___.

Complete:

Three 2s	Draw It	Addition	Multiplication
There are 3 equal groups with 2 in each group.			

Complete

Addition	Multiplication
10 + 10 + 10	
	6 × 5

Reasoning

Use <, > or = to make the statements correct.

3 × 5 ◯ 5 + 5 + 5 + 5

2 × 2 ◯ 2 + 2

10 × 2 ◯ 5 + 5 + 5

Handwriting

Can you remember how we form our cursive letters? Now it's time to practise!

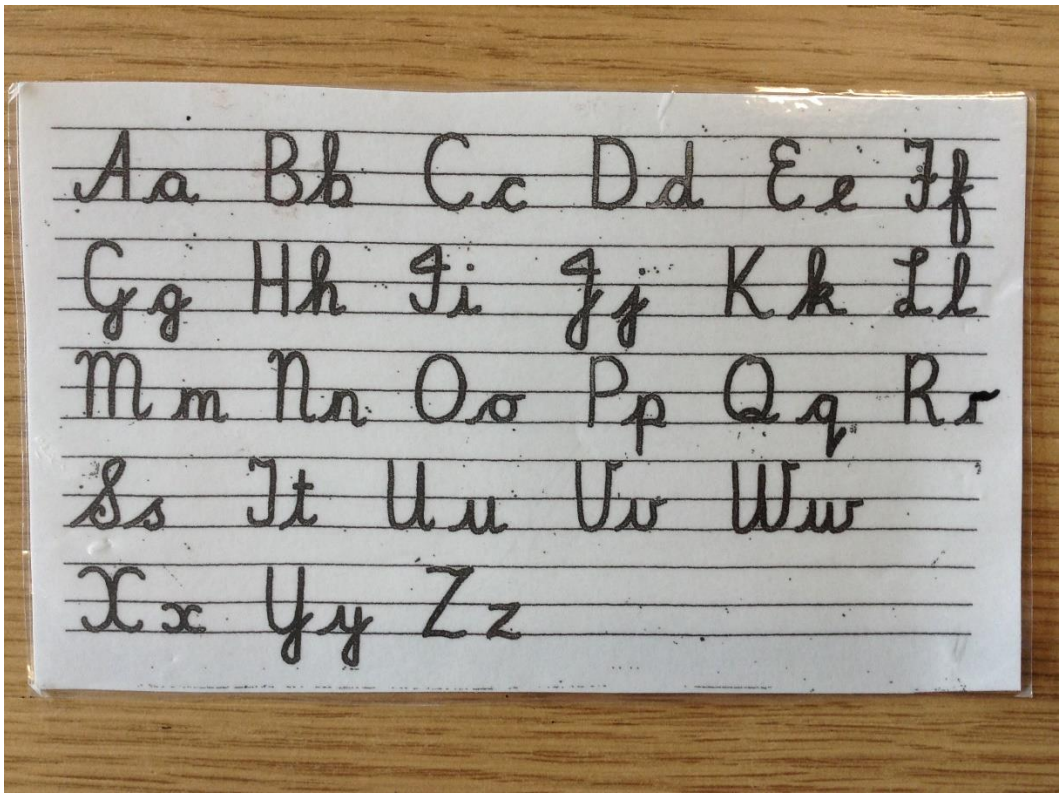

Copy the words on a piece of paper, concentrating on your letter formation

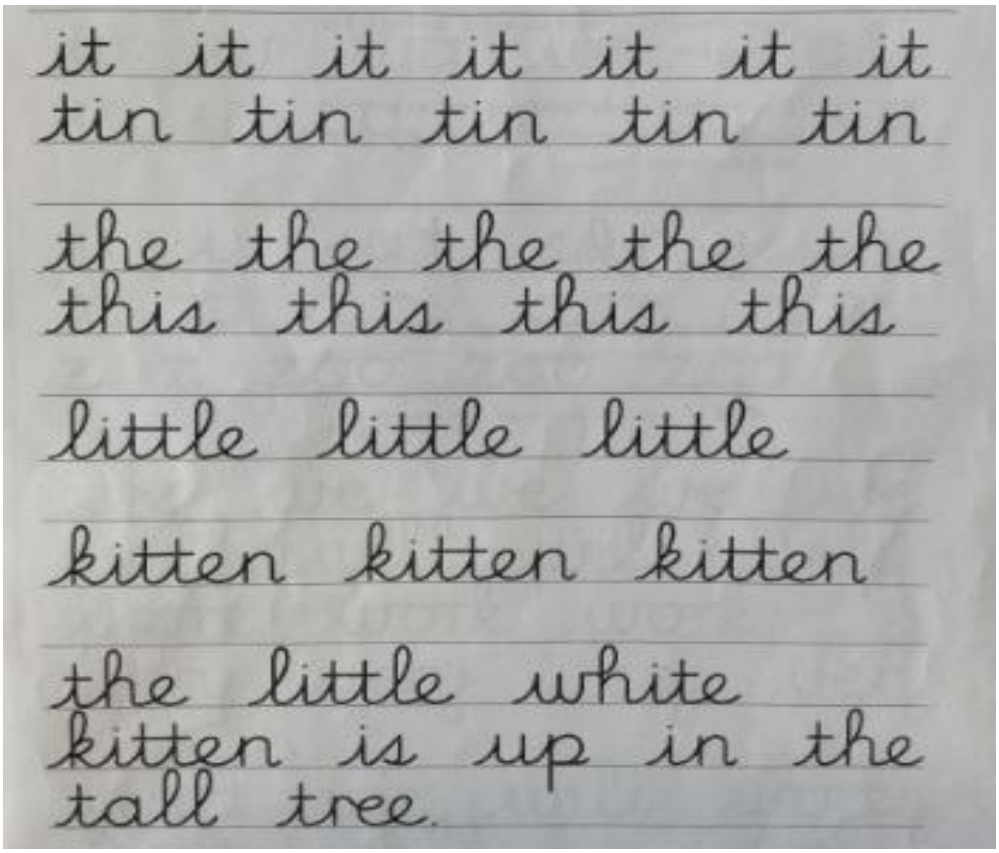

Spellings

Look	Say	Cover	Write	Check	Write	Check	Write	Check
the			*thee*	✗	*the*	✓	*the*	✓
old								
cold								
gold								
hold								
told								

Now choose two of the words to write 2 different sentences.

1. _____

2. _____

Foundation subject - D&T-kites

This half term you are going to be designing and making your own amazing kite! You will have time to find any resources and materials you will need in order to make your kite next week. The materials needed will all depend on your design, but you will need at least two sticks to make the frame. You could use something like garden canes or thin wood dowels. You could also use plastic straws, art straws or bamboo skewers.

First, we need to find out some information about kites. Watch the clip below, it explains how kites fly, and shows a method for making a kite which might be useful for when you make your own kite later.

https://www.youtube.com/watch?v=mc3AUuuj9_I

Now watch the power point 'Parts of a kite' in the supporting documents and draw your own kite labelling parts of the kite and their functions.

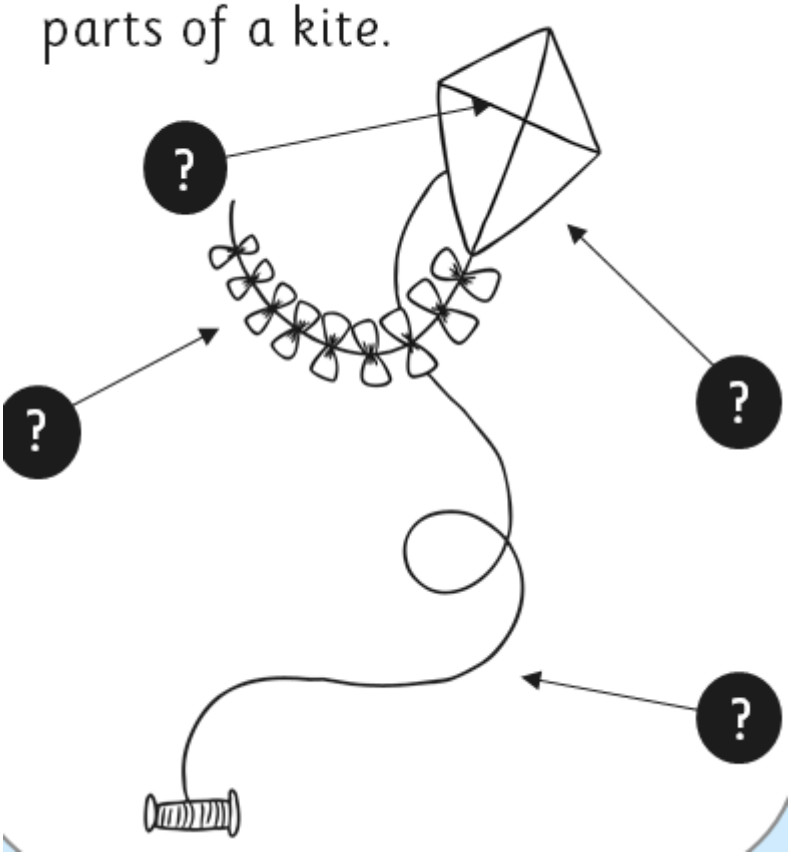

Draw and label the different parts of a kite.