Yr 2, 10.06.20 answers

Maths- 2-D shapes
Fluency

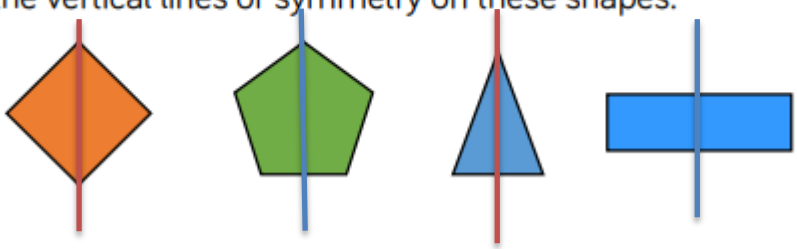

Draw the vertical lines of symmetry on these shapes.

Problem solving

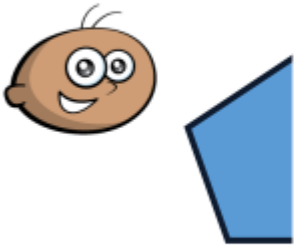

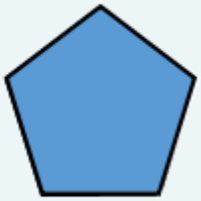

Tommy has placed a mirror on the vertical line of symmetry. This is what he sees:

Can you complete the other half of the shape?

SPaG

a

Draw two lines to name the types of sentences.

There are lots of trees in the rainforest. — statement

Don't cut down the trees. — command

b

Circle the correct homophone for each picture.

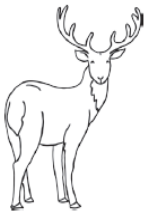

(deer) / dear

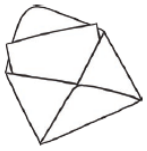

deer / (dear)

c

Underline the verbs in this sentence.

They <u>talked</u> and <u>rode</u> their scooters all the way home.

d

Change this word into an adjective by adding the suffix **–ful** or **–less.**

help

Remember, you may need to make changes.

helpful or helpless

c

Oops, Mr Whoops has made a punctuation mistake. Help him by correcting his apostrophe.

It was Dara's turn to roll the dice next.

f

Extend this sentence using the conjunction 'or'.

I will climb every hill...

Answers will vary.

The rest of the sentence must include 'or' and make sense.

Foundation Subject – Science

No answers for today.