Shotton Hall Primary School
Working together to
S H I N E
Successful, Happy, Inspired and Nurtured towards Excellence

Yr 2, 24.06.20

Maths- multiplication

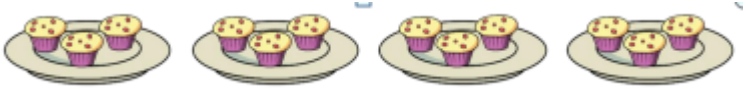

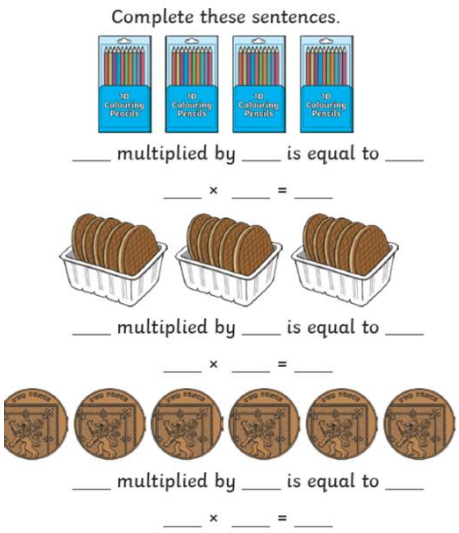

4 X 3 = 12
4 lots of 3 = 12
4 multiplied by 3 = 12

10 multiplied by 4 is equal to 40

10 × 4 = 40

5 multiplied by 3 is equal to 15

5 × 3 = 15

2 multiplied by 6 is equal to 12

2 × 6 = 12

Reasoning

There are four baskets. There are three dolls in each basket. How many dolls are there altogether? Draw an image and write a calculation to represent the problem.	The image could be 4 circles with 3 dots in each. The calculation: 4 × 3 = 12

SPaG

a

Draw two lines to name the types of sentences.

Be careful with the flowers! — command

What lovely daffodils you've planted here! — exclamation

b

Circle the correct homophone for each picture.

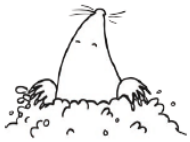

(hole) / whole

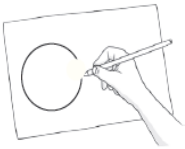

hole / (whole)

c

Underline the adjectives in this sentence.

He wrote down the names of all the <u>funny</u>, <u>lovely</u> people he had met.

d

Change this word into an adjective by adding the suffix **–er** or **–est.**

shiny

Remember, you may need to make changes.

shinier

shiniest

e

Oops, Mr Whoops has made a punctuation mistake. Help him by correcting his comma.

They wanted to eat chicken, potatoes and carrots for dinner.

f

Extend this sentence using the conjunction 'when'.

The class of children saw some busy people...

Answers will vary.

The rest of the sentence must include 'when' and make sense.

D&T

There are no answers needed for today, but you could send me a picture of your design on our Facebook page! It would be lovely to see them.