Year 2 Maths problems

Section 1

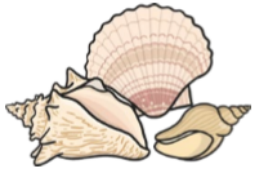

Caitlin and Clare equally shared some shells. There was one left over. Both girls had 16 shells. How many shells did they have altogether?

Section 2

$\square + 30 = 42$

$40 - \square = 22$

$\square + 15 = 30$

Section 3

$\frac{1}{2}$ of 18 is $\square$

$\frac{1}{4}$ of 20 is $\square$

$\frac{1}{2}$ of 12 is $\square$

Section 4

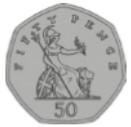

How many 50ps would you need to make £3? Write a multiplication number sentence to show your answer.

Section 5

Which times table are these numbers from?

24 40 20 32 16 36

Section 6

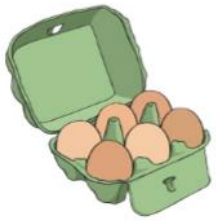

Eggs are packed in boxes of 6. There are 30 eggs altogether. How many boxes are there?

Section 7

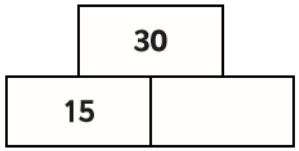

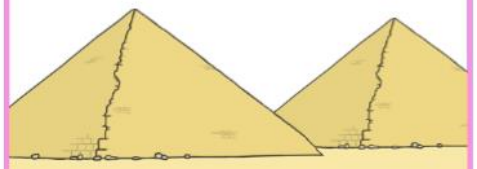

Addition Pyramid

Tip: The bottom numbers add together to make the top number.

Section 8

How many minutes in $2\frac{1}{2}$ hours? Show your working out.