Circle the coins you can use to make the amount.

1.	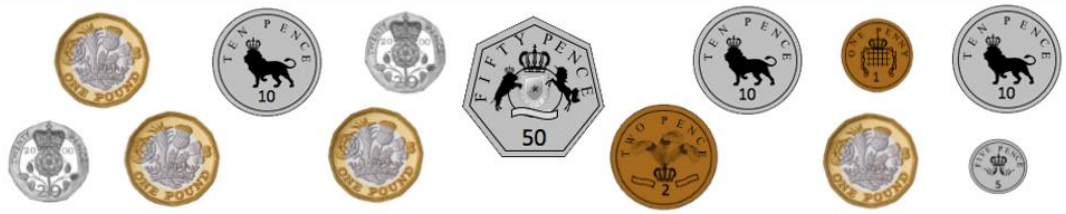	£5
2.	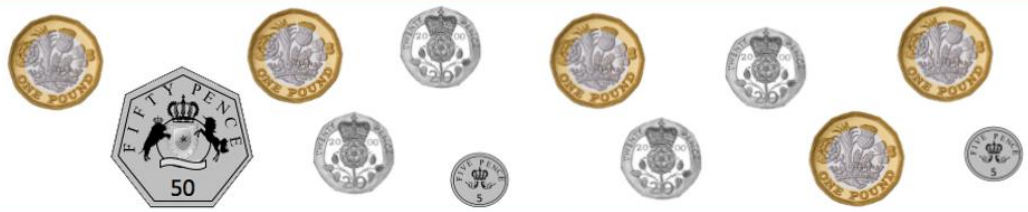	£5 and 10p
3.	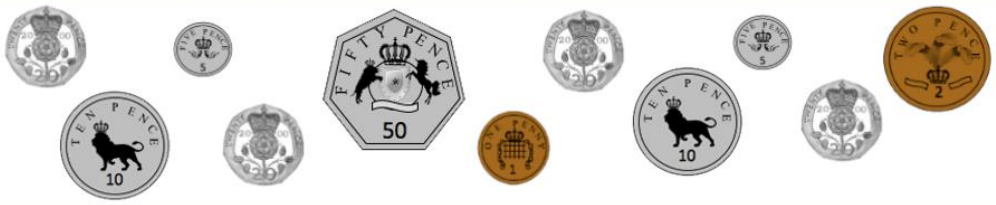	£1 and 50p
4.	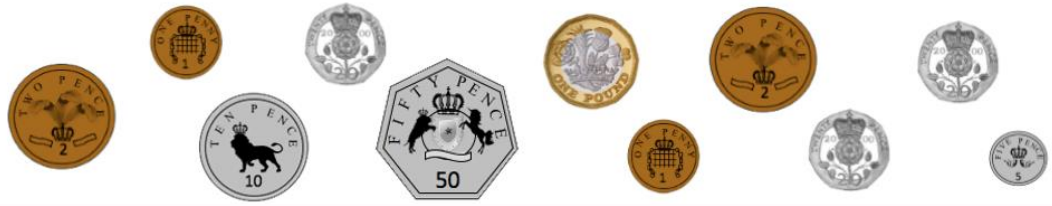	£2 and 20p
5.	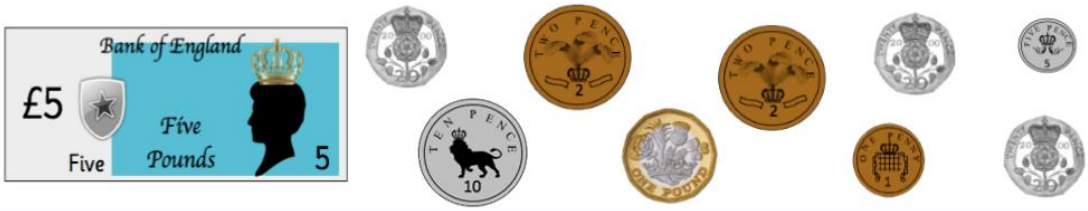	£5 and 75p
6.	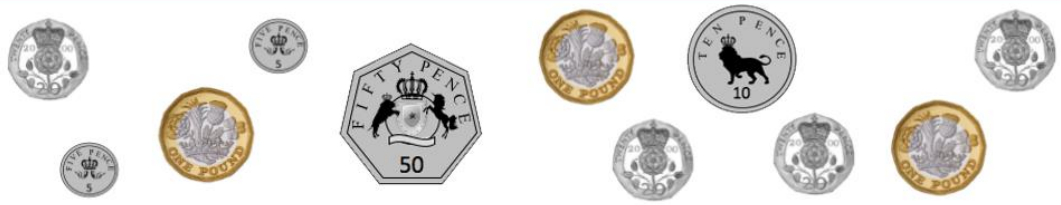	£4 and 40p

Can you draw a different way to make each of these amounts?